Assignment:8 Date: 31/8/21 Subject: Mathematics

Class: 2 Teacher: KalpanaBawa

Lesson Shapes and Patterns

1. Complete the series by drawing the next 3 figures of the pattern.

(i)

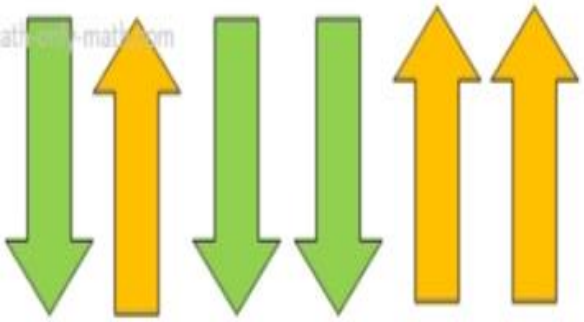

(ii)

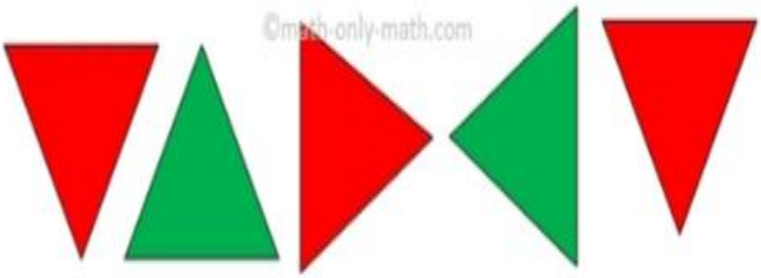

(iii)

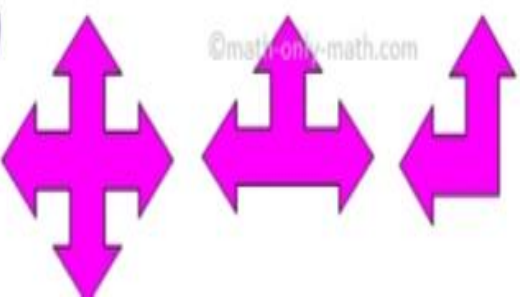

II. Draw the next figure to complete the pattern:

(i)

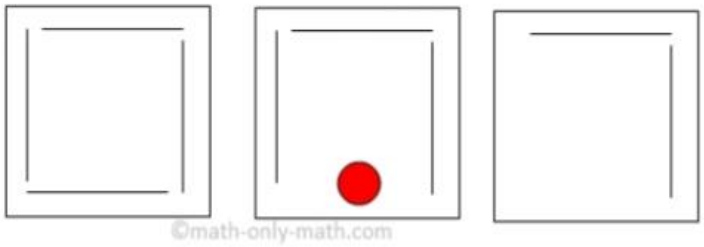

(ii)

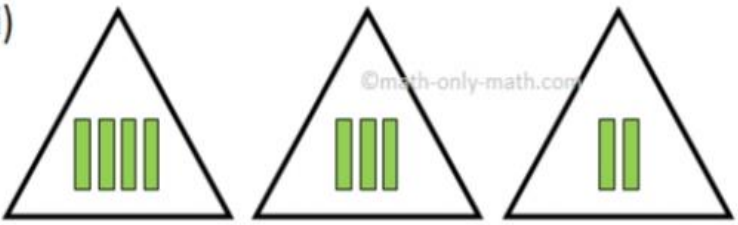

(iii)

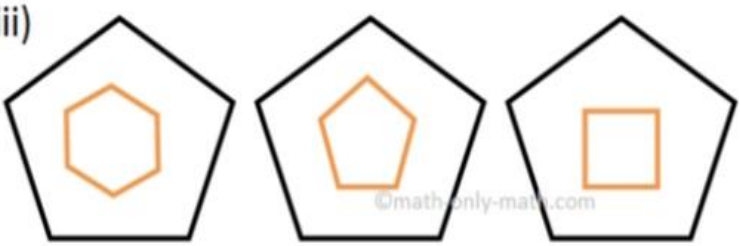

(iv)

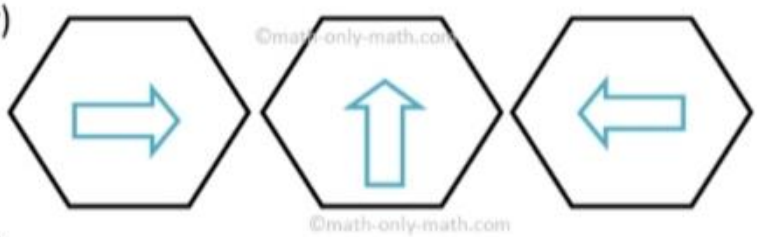

(v)

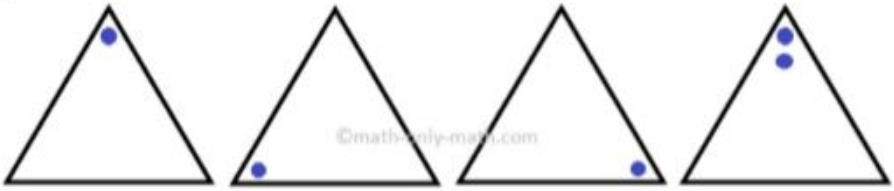

(vi)

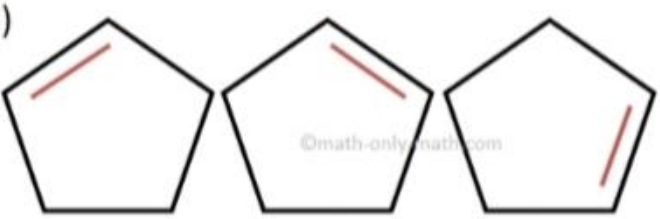

B. Complete the series by drawing the next 3 figures of the pattern.

(i)

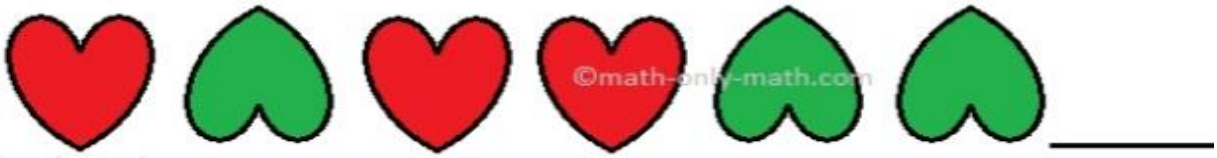

_____

©math-only-math.com

(ii)

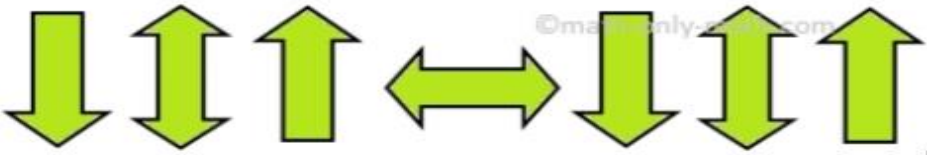

_____

(iii)

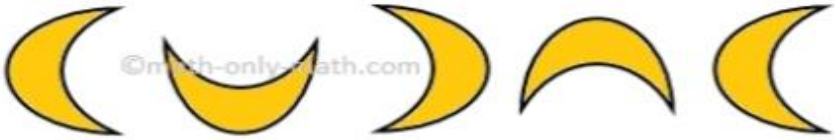

©math-only-math.com

_____

C.

I. 25, 35, 45, ____, 65, 75.

(i) 15 (ii) 40 (iii) 55 (iv) 85

II. 8, 28, 48, _____ , 88.

(i) 38 (ii) 68 (iii) 78 (iv) 98

III. 3, 6, 9, 12, ____ , 18, 21.

(i) 10 (ii) 15 (iii) 17 (iv) 24

IV. 1, 2, 4, 8, _____ , 32, 64.

(i) 30 (ii) 35 (iii) 45 (iv) 16

V. 10, 100, _____ , 10000, 100000

(i) 1000 (ii) 2000 (iii) 1000000 (iv) 10000000